Addition

Challenge Cards

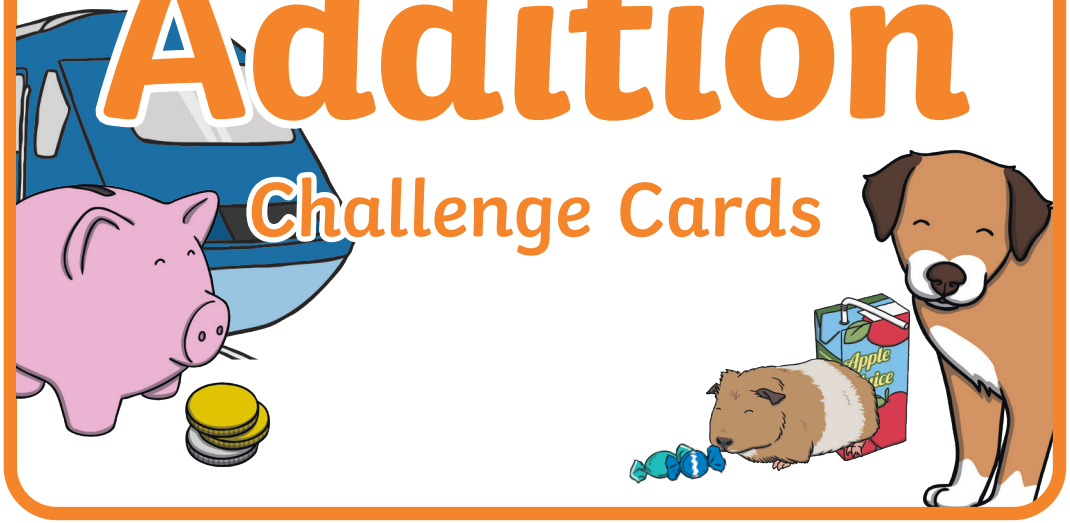

Addition

1.

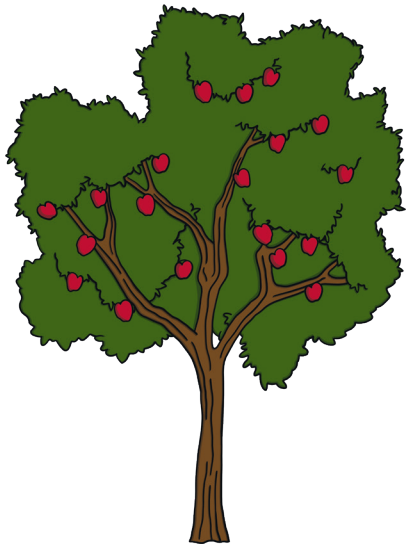

The tree in my garden was 10 metres tall. This year it has grown 5 metres. How tall is it now?

Addition

2.

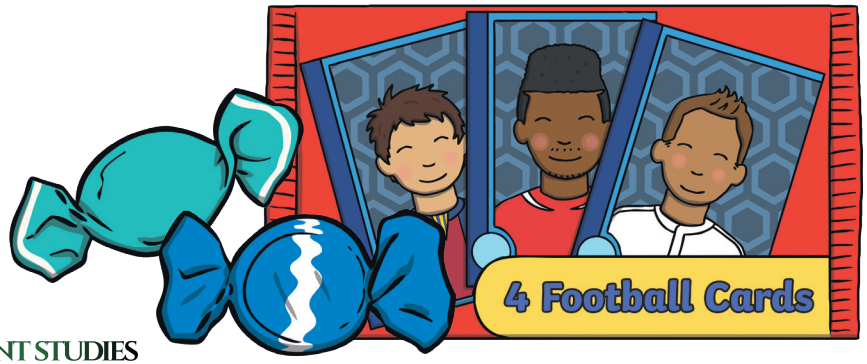

I bought a packet of football cards for $3 and some lollies for $2. How much did I spend?

Addition

3.

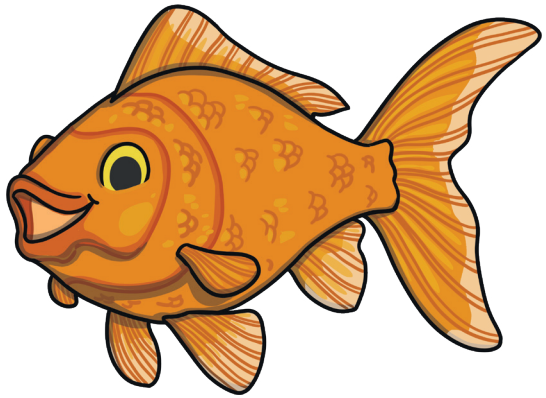

I had 4 fish in my tank. I then bought 5 more. How many fish do I have now?

REGENT STUDIES
Focused education on life's walk!
www.regentstudies.com

Addition

4.

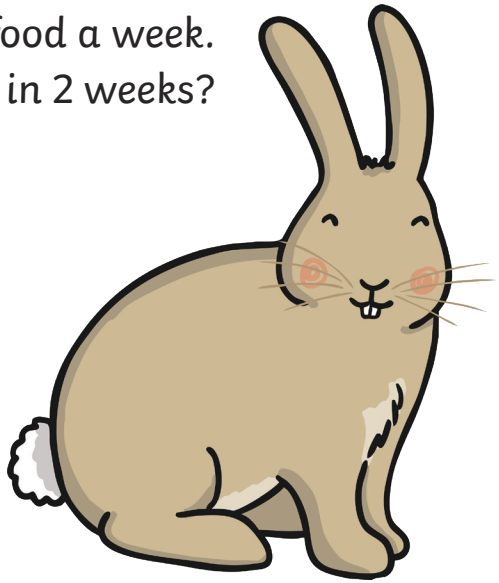

My rabbit eats 2kg of food a week. How much does he eat in 2 weeks?

Addition

5.

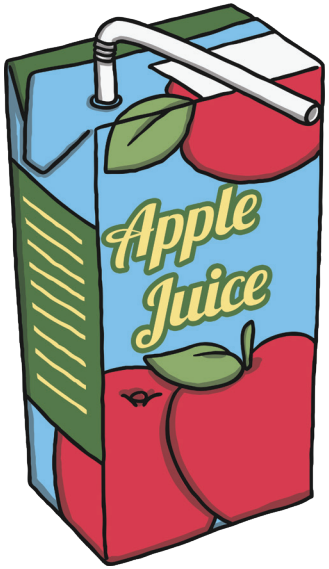

Apple juice used to cost $1 but the price has gone up by $2. How much does apple juice cost now?

Addition

6.

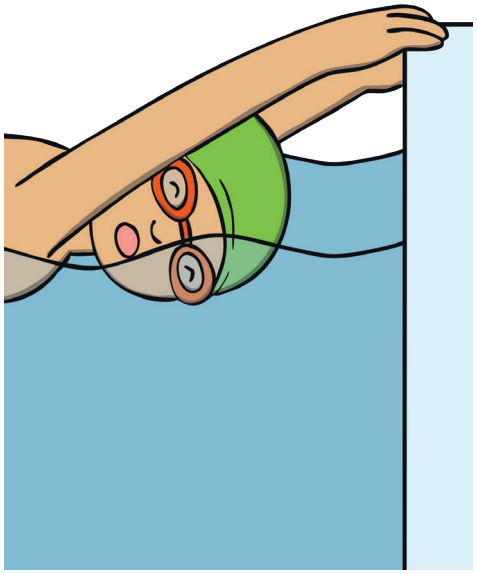

I swim 17 lengths. I then decide to swim 3 more before I get out. How many lengths do I swim in total?

Addition

7.

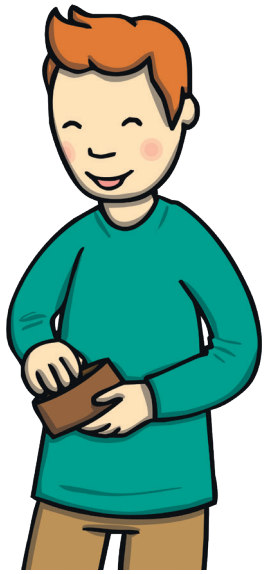

I get $3 pocket money. Mum increases it by $6. How much do I get now?

REGENT STUDIES
Focused education on life's walk!
www.regentstudies.com

Addition

8.

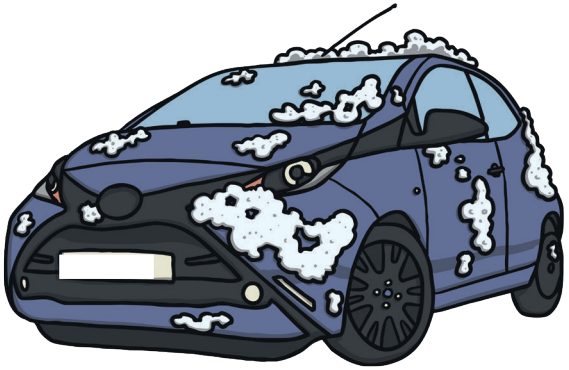

Dad pays me $7 for cleaning his car and Gran pays me $3. How much do I get for cleaning both cars?

Addition

9.

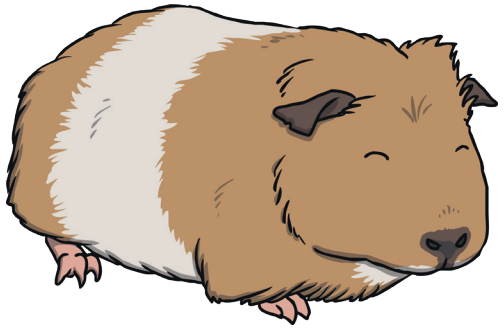

I have 3 guinea pigs, 2 hamsters and 5 fish. How many pets do I have altogether?

Addition

10.

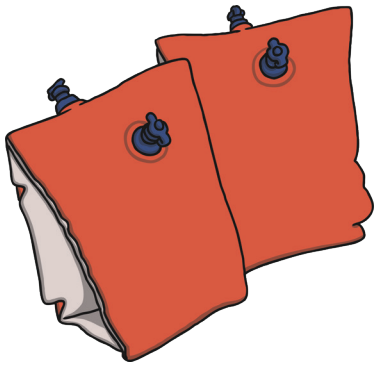

We do a sponsored swim to raise money for our class trip. I raise $6, Ben raises $5 and Alice raises $1. How much do we make between us?

Addition

11.

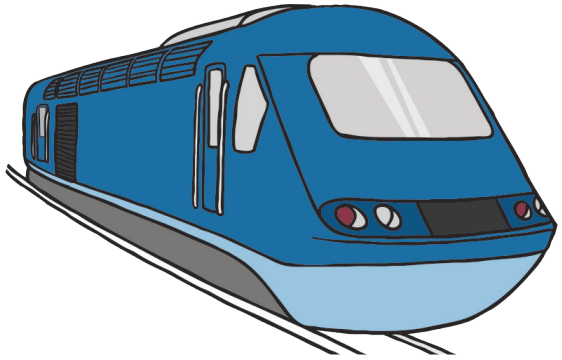

Mum's train ticket costs $14, mine and my brother's is $3 each. How much does our train journey cost in total?

Addition

12.

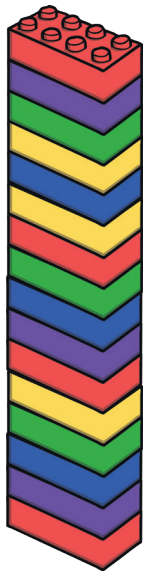

My tower is 12cm high. I manage to build it 3cm higher before it falls over. How high was my tower before it fell?

Addition

13.

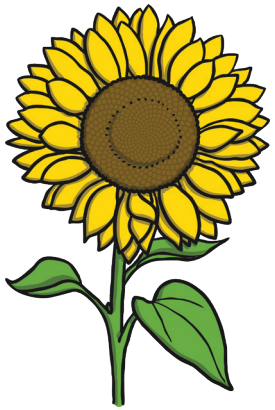

My sunflower measures 15cm. This week it grew 4cm taller. How tall is my sunflower now?

Addition

14.

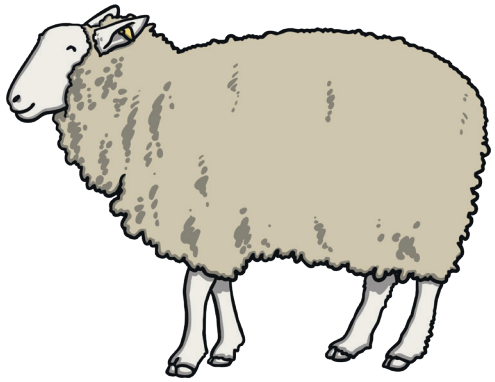

I have 3 sheep. When they have been sheared their wool weighs, 3kg, 2kg and 4kg. How much does the wool weigh altogether?

Addition

15.

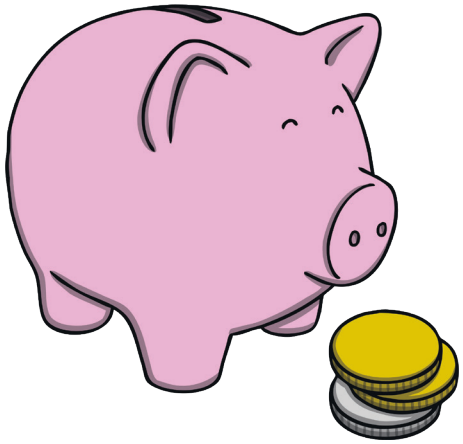

I have 25c in my piggy bank. My purse is empty. How much money do I have in total?

Addition

16. Each week I weigh myself. Last week I weighed 17 kilos. I weigh exactly the same this week. Finish my number sentence.

17 + ___ = 17

Addition

17.

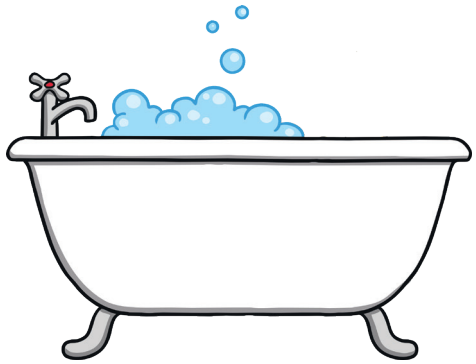

I fill my baby sister's bath with 12 litres of hot water and 8 litres of cold water. How much water is in the bath?

Addition

18.

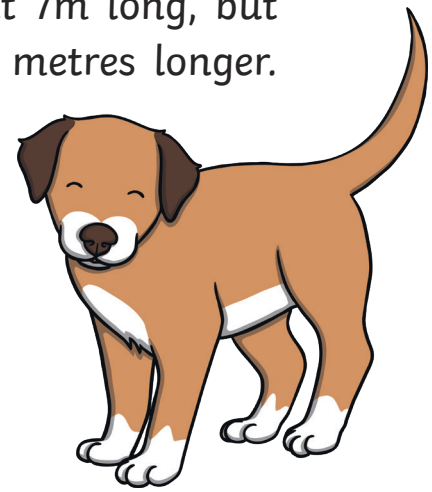

Mum and I are making a run for our dog. We were going to make it 7m long, but then decide to make it 2 metres longer. How long is the run now?

REGENT STUDIES
Focused education on life's walk!
www.regentstudies.com

Addition Challenge Card Answers

1. The tree in my garden was 10 metres tall. This year it has grown 5 metres. How tall is it now? **15 metres**
2. I bought a packet of football cards for $3 and some lollies for $2. How much did I spend? **$5**
3. I had 4 fish in my tank. I then bought 5 more. How many fish do I have now? **9**
4. My rabbit eats 2kg of food a week. How much does he eat in 2 weeks? **4kg**
5. Apple juice used to cost $1 but the price has gone up by £2. How much does apple juice cost now? **$3**
6. I swim 17 lengths. I then decide to swim 3 more before I get out. How many lengths do I swim in total? **20**
7. I get $3 pocket money. Mum increases it by $6. How much do I get now? **$9**
8. Dad pays me $7 for cleaning his car and Gran pays me 3. How much do I get for cleaning both cars? **$10**
9. I have 3 guinea pigs, 2 hamsters and 5 fish. How many pets do I have altogether? **10**
10. We do a sponsored swim to raise money for our class trip. I raise $6, Ben raises $5 and Alice raises $1. How much do we make between us? **$12**
11. Mum's train ticket costs $14, mine and my brother's is $3 each. How much does our train journey cost in total? **$17**
12. My tower is 12cm high. I manage to build it 3cm higher before it falls over. How high was my tower before it fell? **15cm**
13. My sunflower measures 15cm. This week it grew 4cm taller. How tall is my sunflower now? **19cm**
14. I have 3 sheep. When they have been sheared their wool weighs, 3kg, 2kg and 4kg. How much does the wool weigh altogether? **9kg**
15. I have 25c in my piggy bank. My purse is empty. How much money do I have in total? **25c**
16. Each week I weigh myself. Last week I weighed 17 kilos. I weigh exactly the same this week. Finish my number sentence.
    17 + **0** = 17
17. I fill my baby sister's bath with 12 litres of hot water and 8 litres of cold water. How much water is in the bath? **20 litres**
18. Mum and I are making a run for our dog. We were going to make it 7m long, but then decide to make it 2 metres longer. How long is the run now? **9m**